Multiplication: Worksheet -14

1. Write multiplication sentences by 6 and fill in the blanks.

a) 6 + 6 + 6 + 6

b) 6 + 6

c) 6

d) 6 + 6 + 6 + 6 + 6

2. Skip count by 6s and fill in the blanks.

a) 3 × 6 = _____

b) 2 × 6 = _____

c) 1 × 6 = _____

d) 7 × 6 = _____

3. Add 1 shaded square to each row in the rectangles. Write the multiplication sentence for it.

a)

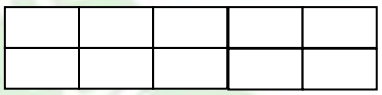

2 × 5 and _____ more

2 × _____ = _____

b)

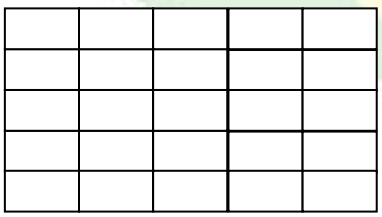

5 × 5 and _____ more

_____

c)

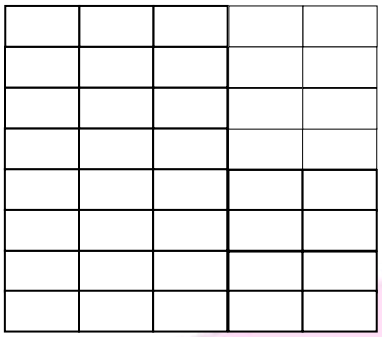

8 × 5 and _____ more

_____

d)

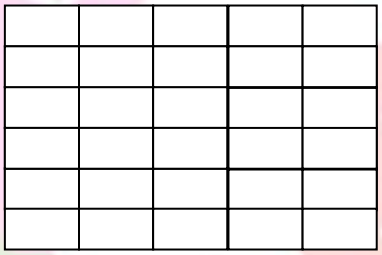

6 × 5 and _____ more

_____

4. There are 8 apples in a basket. Find the number of apples in 6 baskets.

5. Frame a story problem for a sentence 3 × 6 = 18.

6. 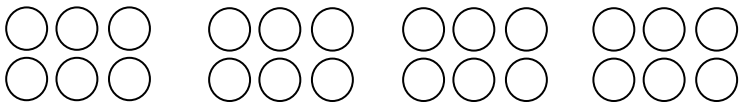

_____ groups of _____ balls

_____ × _____ = _____

7. Write 6 table.

8. What do you observe by seeing the answers of 3 table and 6 table.

9. If you half the answers of 6 table which table answers will come.

10. Do the patterns.

10, 16, 22, 28, _____, _____

100, 94, 88, 82, _____, _____

HOTS :

1. A Lion eats 3 kg of meat a day. How much meat does it eat in a week ?

2. By how much is 6 × 6 less than 6 × 10 ?