Shapes: Worksheet -20

1. Complete the given patterns.

a) 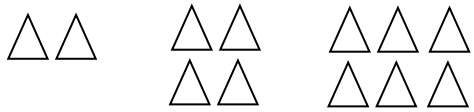 , _____, _____

b) 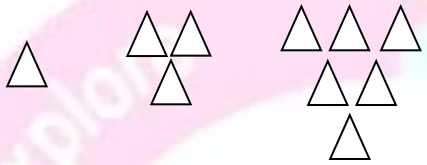 , _____, _____

c) 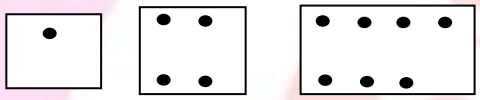 , _____, _____

2.

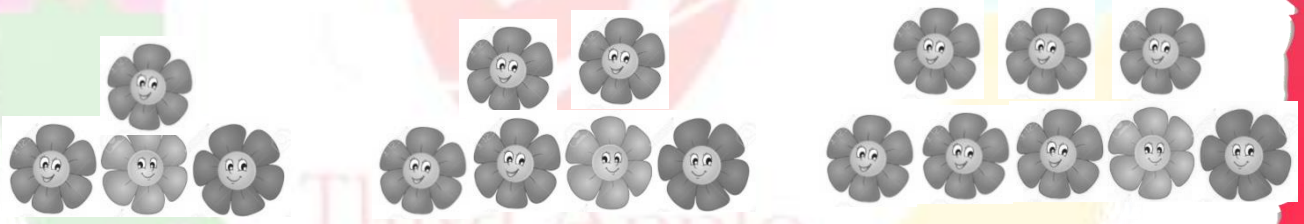

How many flowers will be there in pattern 4.

3.

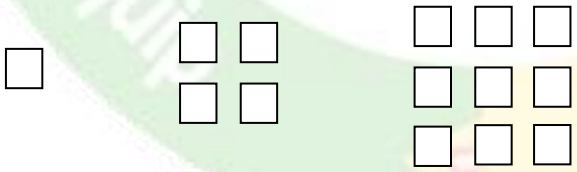

How many squares will be there in pattern 5.

4.

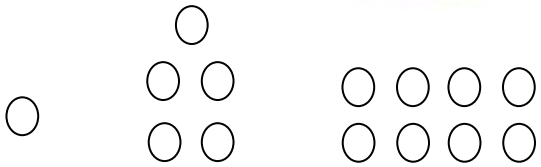

How many circulars will be there in pattern 5.

5. Do the following:

a) 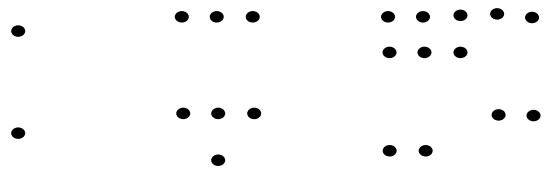

b) A B C B D D A B C B

c) 2 4 1 3 2 2 1 2 4 1 3 2

d) ↑↑↑↑↑↑↑↑↑↑ ↑↑↑↑↑↑↑ ↑↑↑↑↑

HOTS:

1. Which of the following figures will complete the pattern in given figure.

a) 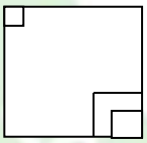

b) 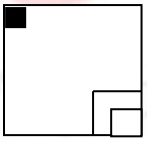

c) 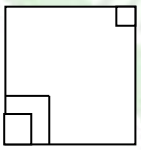

d) 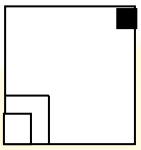

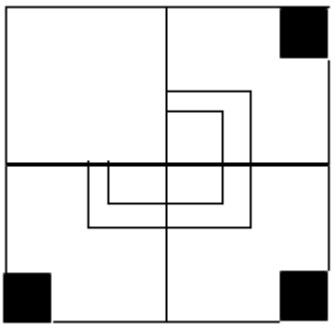