Shapes: Worksheet -12

1. Draw solid shapes.

2. How many circular faces are there in cylinder.

3. Name the shape which has all square flat faces.

4. How many faces are there in cuboid.

5. Name the shape which has one flat face and one curved face.

6. Name the shape which has one curved face and two flat faces.

7. Name the solid shapes which has curved faces.

8. Complete the table.

Shape	Name	Related flat shape
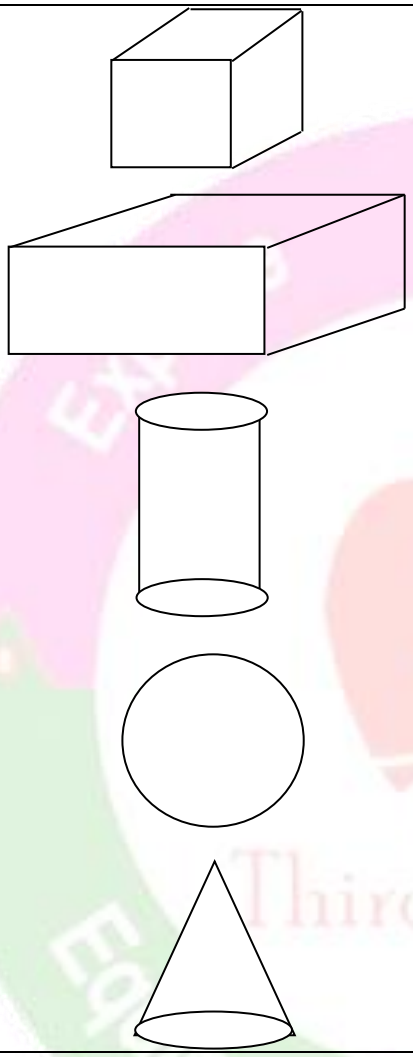		

9.

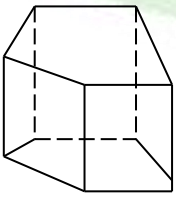

How many rectangular faces are there in the given figure.

10. Find the odd one out.

a) 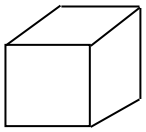

b) 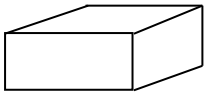

c) 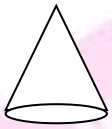

d) 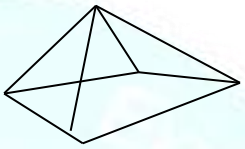

HOTS:

1.

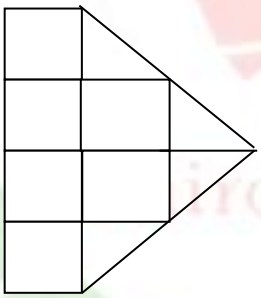

How many squares are there in the given figure?