Shapes: Worksheet -10

1. Write the properties of square?

2. Write the properties of rectangle?

3. Write the properties of triangle?

4. Complete the given table.

S. No.	Shape	Name	examples
1.	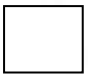		
2.	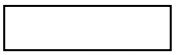		
3.	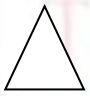		
4.	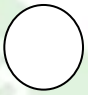		
5.	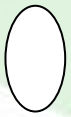		

5. Complete the table.

S. No.	Shape	No. of corners	No. of sides
1.	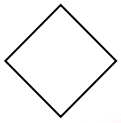		
2.	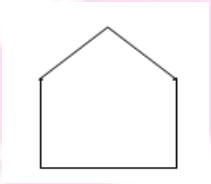		
3.	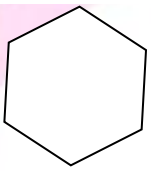		
4.	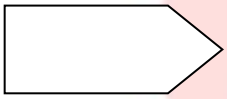		
5.	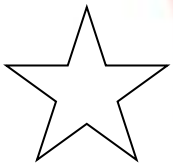		
6.	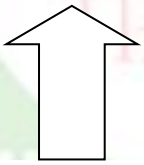		
7.	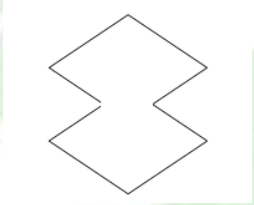		
8.	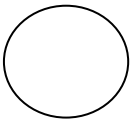		

9. 10.	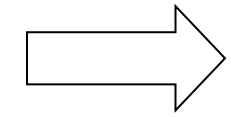 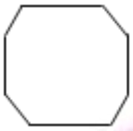		

HOTS:

1.

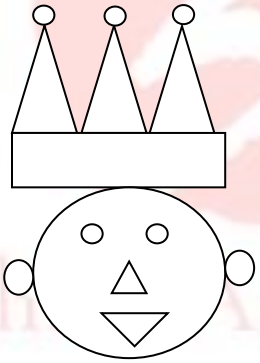

Find the correct number of each shape in the given figure.

Circles	Rectangles	Triangles