Shapes: Worksheet -9

1. Draw the all flat shapes.

2. Name the figure which has 3 sides and 3 corners.

3. How many match sticks (minimum) are needed to make rectangle.

4. Can we make circle using match sticker and why?

5. Complete the given table.

S. No.	Shape	Name	No. of sides	No. of corners	examples
1.	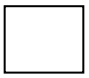	Square			
2.	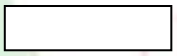				
3.	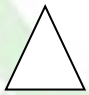				
4.	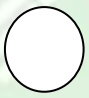				
5.	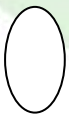				

6. Complete the table.

Shape	No. of match sticks are used
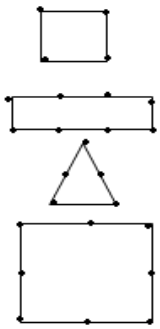	

7. Can we made a square by using 6 match sticks and why.