Shapes: Worksheet -5

1. Complete the following

S. No.	Shape	No. of standing lines	No. of sleeping lines	No. of slanting lines	No. of curved lines
1.	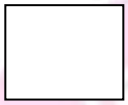				
2.	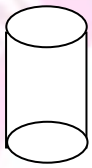				
3.	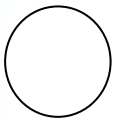				
4.	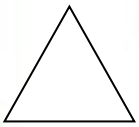				
5.	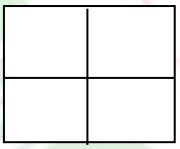				
6.	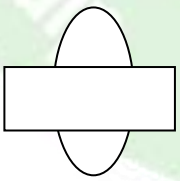				
7.	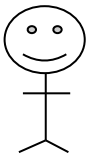				

8.	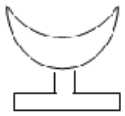				
9.	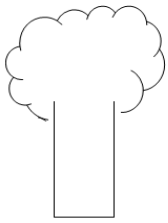				
10.	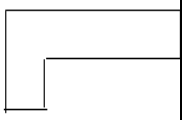				