Shapes: Worksheet - 4

1. Complete the table.

Type of line	No. of lines	Figure a	Figure b	Figure c
Sleeping lines Standing lines Slanting lines Curve lines				

a) 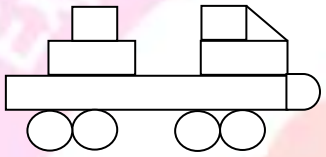

b) 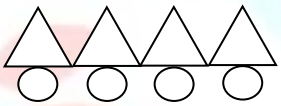

c) 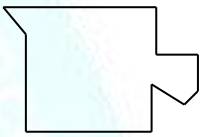

2. Draw any two pictures. It should be containing all types of lines.

3. Draw the figures which contains only straight lines.

4.

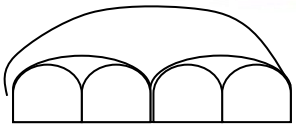

How many curved lines are there in the given figure.

5. Draw figures using only curves.

6. How many standing lines are used in a given word.

S H A P E S

7. How many curved lines are used in a given word.

C U R V E S

8. Write two numbers that made only with curves.

HOTS:

1. Draw figure by using standing lines and curved lines.