Numbers 50 to 100: Worksheet – 17

1. Write the number for given 10 – frames.

a) 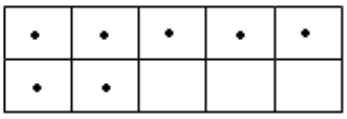

b) 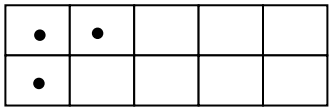

c) 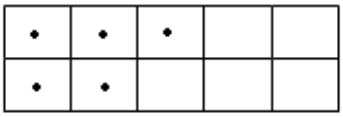

d) 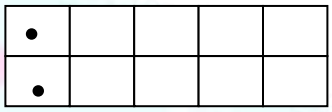

2. Use 10 frames to add the given numbers.

a) 8 + 3 = b) 7 + 8

c) 6 + 4 = d) 6 + 6 e) 5 + 3 =

3. Draw a picture to show the given additions.

a) 9 + 5 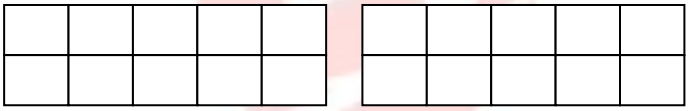

How many did you use to 'Make 10' with 9 ? _____

How many extra were there _____

b) 8 + 4 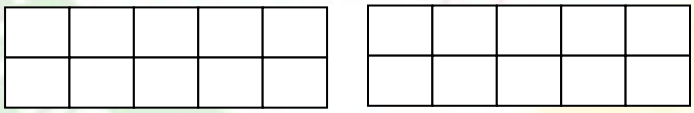

How many did you use to 'Make 10' with 8 ? _____

How many extra were there _____

c) 7 + 6 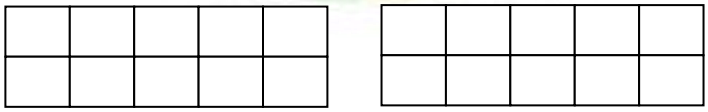

How many did you use to 'Make 10' with 7 ? _____

How many extra were there _____

d) 6 + 5

How many did you use to 'Make 10' with 6 ?
How many extra were there ?

e) 5 + 8

How many did you use to 'Make 10' with 5 ?
How many extra were there ?

HOTS :

1. Write the fact of famity 10 ?