Numbers 50 to 100: Worksheet – 16

1. Find the total number of objects.

a) 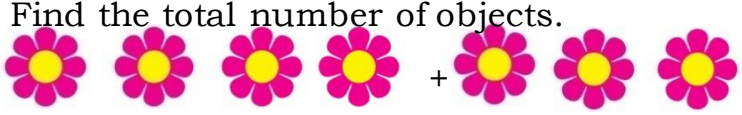 =

☐ + ☐ = ☐

b) 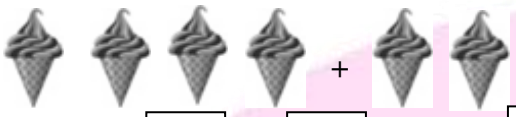 =

☐ + ☐ = ☐

c) 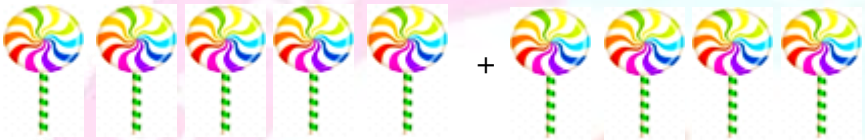 =

☐ ☐ ☐

\+ =

2. Do the followng.

a) 2
+ 3
_____
_____

b) 3
+ 4
_____
_____

c) 2
+ 1
_____
_____

d) 6
+ 1
_____
_____

3. Draw the ten frames for given number.

a) 3

b) 6

c) 8

d) 11

4. Write the addition fact.

a) 2, 3, 5

b) 3, 1, 4

5. Add mentally.

a) 2 + 3 = b) 4 + 2 = c) 3 + 1 = d) 5 + 3 =

6. Fill the blanks.

a) The symbol of addition _____.

b) The result in addition is called _____.

c) 5 + 4 = _____.

d) 3 + 3 = _____.