Addition: Worksheet – 7

1.

a) O + O = _____ + _____ = _____

b) OO + OO = _____ + _____ = _____

c) OOO + OOO = _____ + _____ = _____

d) OOOO + OOOO = _____ + _____ = _____

2. Draw the mangoes. Find how many mangoes are in all.

a) ( ) + ( ) = 3 + 3= _____

b) ( ) + ( ) = 5 + 5 = _____

c) ( ) + ( ) = 1 + 1 = _____

d) ( ) + ( ) = 2 + 2 = _____

3. Add the following numbers.

a) 1
+ 1
_____
_____

b) 2
+ 2
_____
_____

c) 4
+ 4
_____
_____

d) 3
+ 3
_____
_____

e) 0
+ 0
_____
_____

4. Draw the pictures to show the given additions.

a) 3 + 3 = 6 b) 2 + 2 = 4

HOTS :

1. Sita has 4 toffees. Ramya has double of toffees of Sita. How many toffees does

Ramya have ?