Counting Numbers below 10: Worksheet -4

1. Draw the beads in ten frames according to the given number.

a) 5 –

b) 3 –

c) 8 –

d) 6 –

e) 2 –

2. Count and write the number of beads in given ten frames.

a)

•	•			
•	•	•		

b)

•				
•				

c)

•	•	•	•	•
•	•	•		

d)

e)

•	•	•	•	
•	•			

3. Complete the table.

	10 frames	How many in all?	How many to make 10?
a)	. . . .		
b)	. . . .		
c)	. . 		
d)	. . . .		
e)	. . . . . .		

HOTS:

1. Where do these numbers go 6,4,10? Sita has _____ toffees. Her mother gave

_____ toffees. Now she has _____ toffees in all.