Counting Numbers below 10: Worksheet -27

1. Circle the smaller things and underline bigger things.

a) 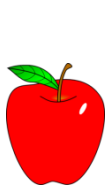 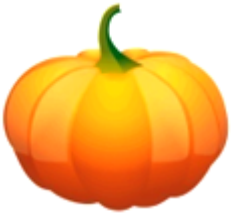

b) 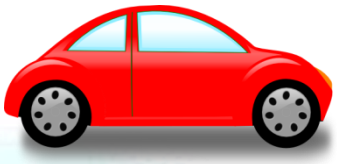 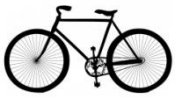

c) 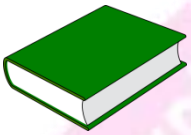 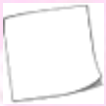

d) 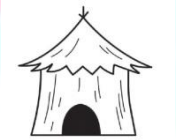 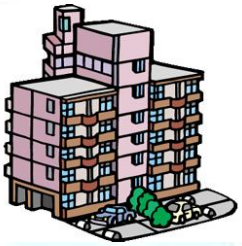

e) 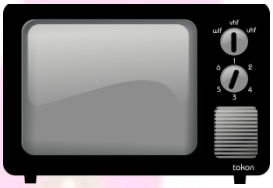 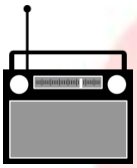

f) 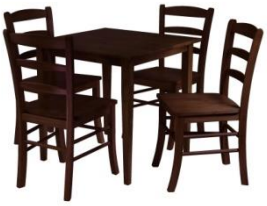 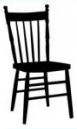

2. Draw an object bigger than the pencil and an object smaller than the pencil ?

Objects	Big in size	Small in size
a) 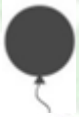		
b) 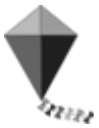		
c) 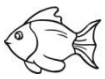		

d) 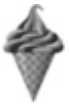 e) 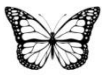		

3. True or false :

a) Eraser is big in size than a box. [ ]

b) Apple is small in size than watermelon. [ ]

c) Saree is small in size than a frock. [ ]

d) Bed is small in size than study table. [ ]