Counting Numbers below 10: Worksheet -15

1. Make the given objects into 9 objects.

a) 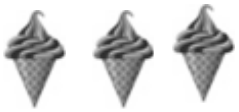

b) 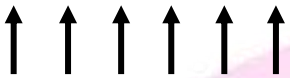

c) 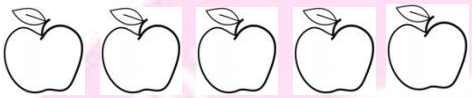

d) 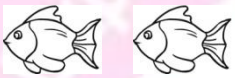

2. Fill the missing numbers.

a) 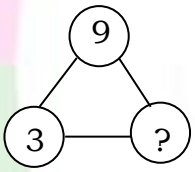

b) 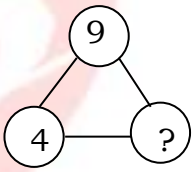

c) 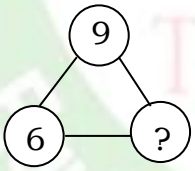

d) 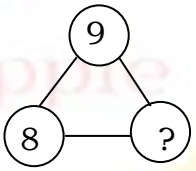

e) 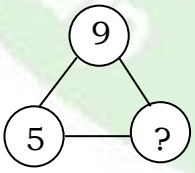

f) 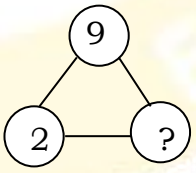

3. Write any 5 pairs of 9 and flip them.

4. Put a (√) mark on the correct pair of 9.

a) 8 and 1 [ ]

b) 3 and 7 [ ]

c) 5 and 2 [ ]

d) 9 and 0 [ ]

e) 2 and 7 [ ]

HOTS : 1. Draw a number pair for 9 by drawing your own picture.