Shapes: Worksheet – 3

1.

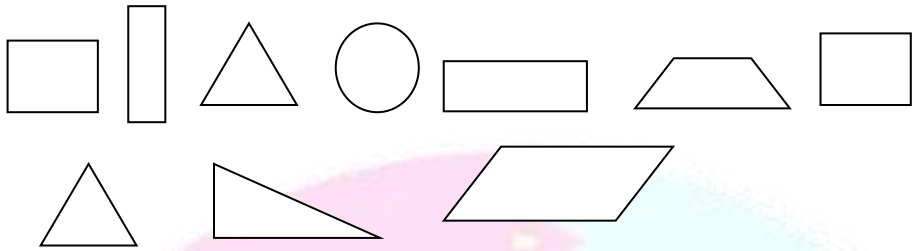

Colour the shapes which has 4 sides.

2.

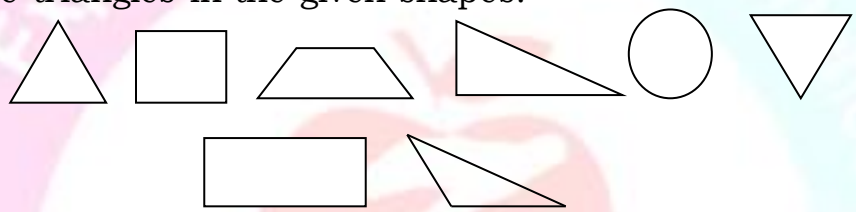

Circle the triangles in the given shapes.

3. Complete the table.

	Shape	No. of sides	No. of corners
a)	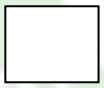		
b)	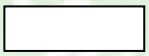		
c)	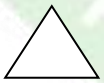		
d)	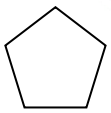		
e)	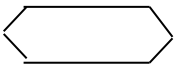		

4. True (or) False.

a) Circle has 3 sides. [ ]

b) Triangle has 4 sides. [ ]

c) Rectangle has 4 corners. [ ]

d) Circle has no corners. [ ]

HOTS :

1. Look at the 2 shapes. Write 1 thing that is same.

a) 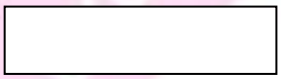

b) 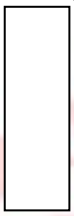