Counting Numbers below 10: Worksheet -10

1. Draw a ten –frame.

2. Draw each number in the ten frames.

a) 6 –

b) 3 –

c) 4 –

d) 7 –

e) 8 –

3. Count and write the number given in 10 – frames.

a) _____

b) _____

c) _____

d) _____

e) _____

4. Draw each number in the 10 – frame. Write how many more (or) less is required to make 10.

a) 6

How many to make 10 ?

b) 8

How many to make 10 ?

c) 4

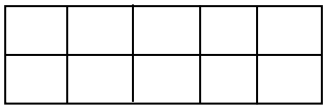

How many to make 10 ?

d) 7

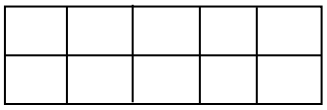

How many to make 10 ?

e) 3

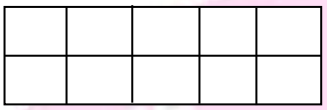

How many to make 10?

HOTS:

1.

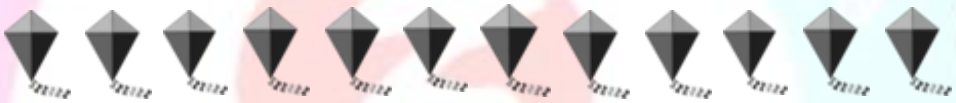

Make 10 kites in all.